EVERWIN VIDHYASHRAM SR. SEC. SCHOOL

YEARLY ASSESSMENT

NAME: _____ PREKG - _____

24.03.2020 MATH ORAL 20 Marks

I.

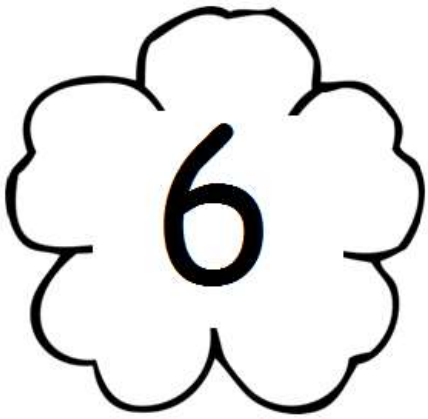

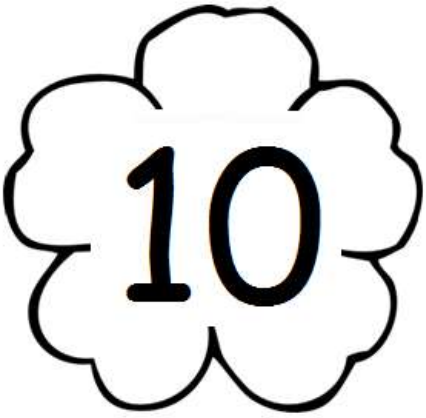

Identify the numbers 2 x 3 = 6

II.

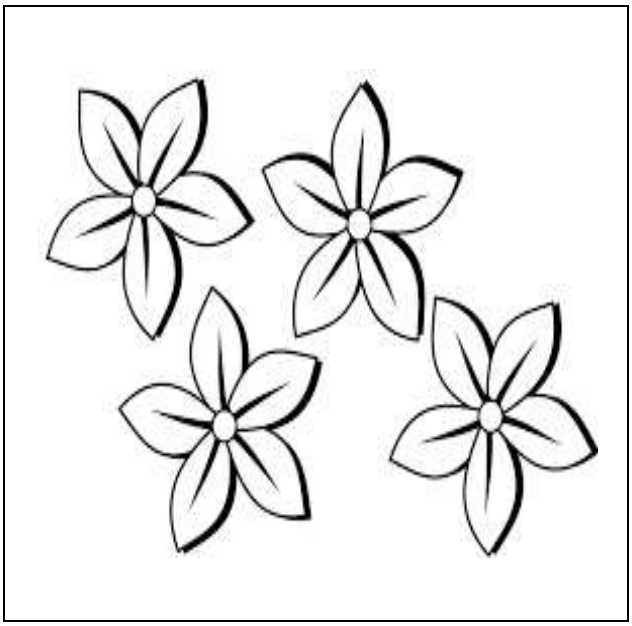

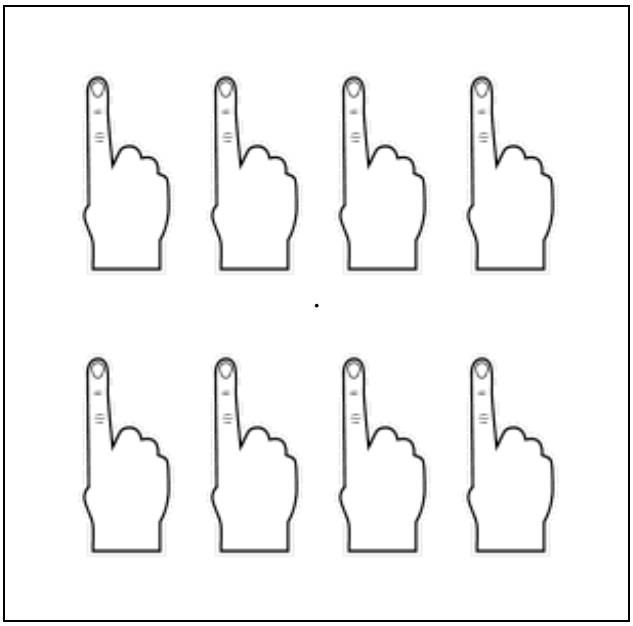

Count and tell the correct number 2 x 2 = 4

III. Tell the numbers 10 Marks

1 to 10