EVERWIN VIDHYASHRAM
PERIODIC ASSESSMENT - 1

NAME : _____ LKG –

17.07.2019 MATH WRITTEN MARKS :20

I. Number Dictation 4 x 1 = 4

a.	4	b.	7	c.	10	d.	1

II. Count and Circle the correct number 3 x 2 = 6

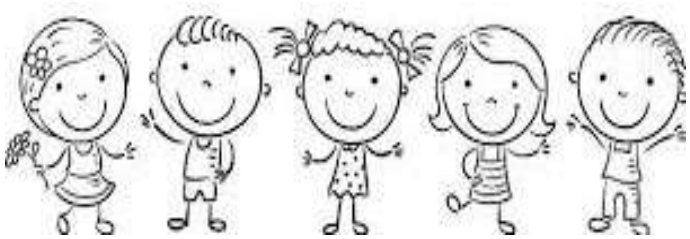	5	6	8
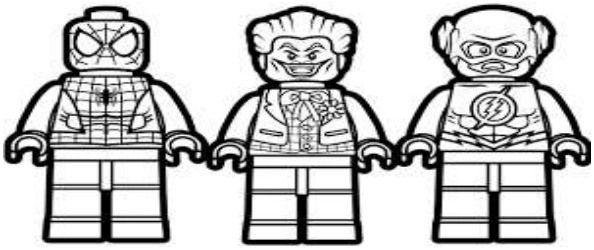	1	2	3
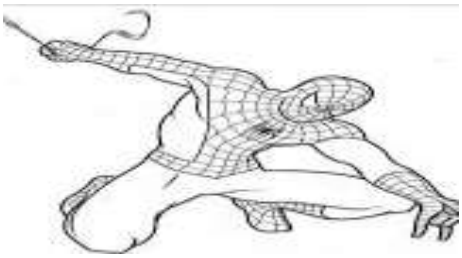	1	3	4

III.

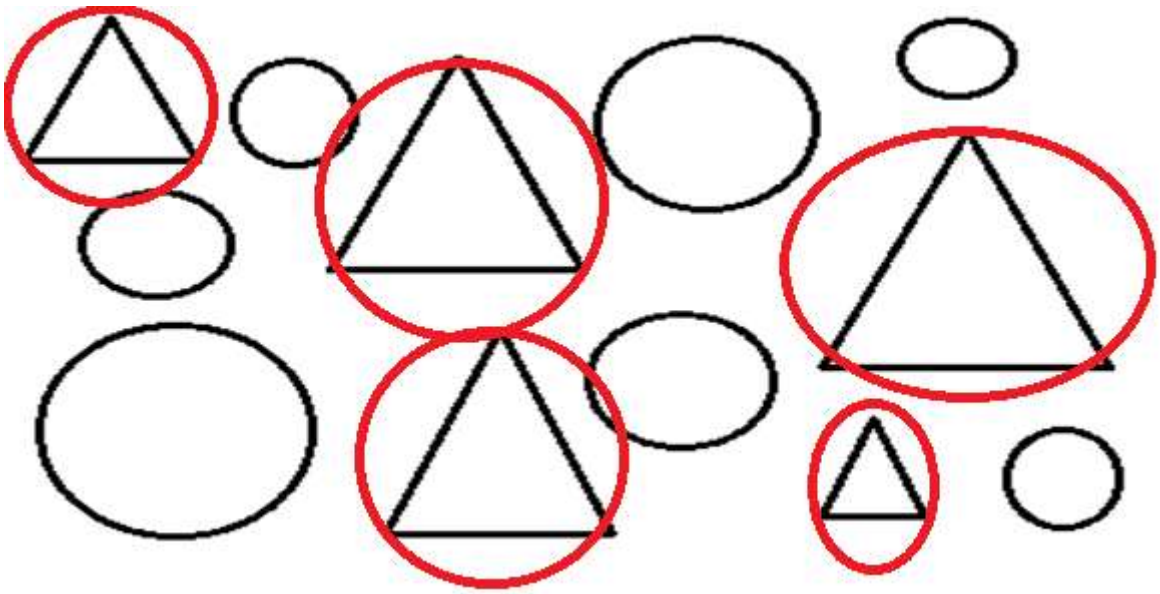

Circle the TRIANGLES 5 x 1 = 5

IV.

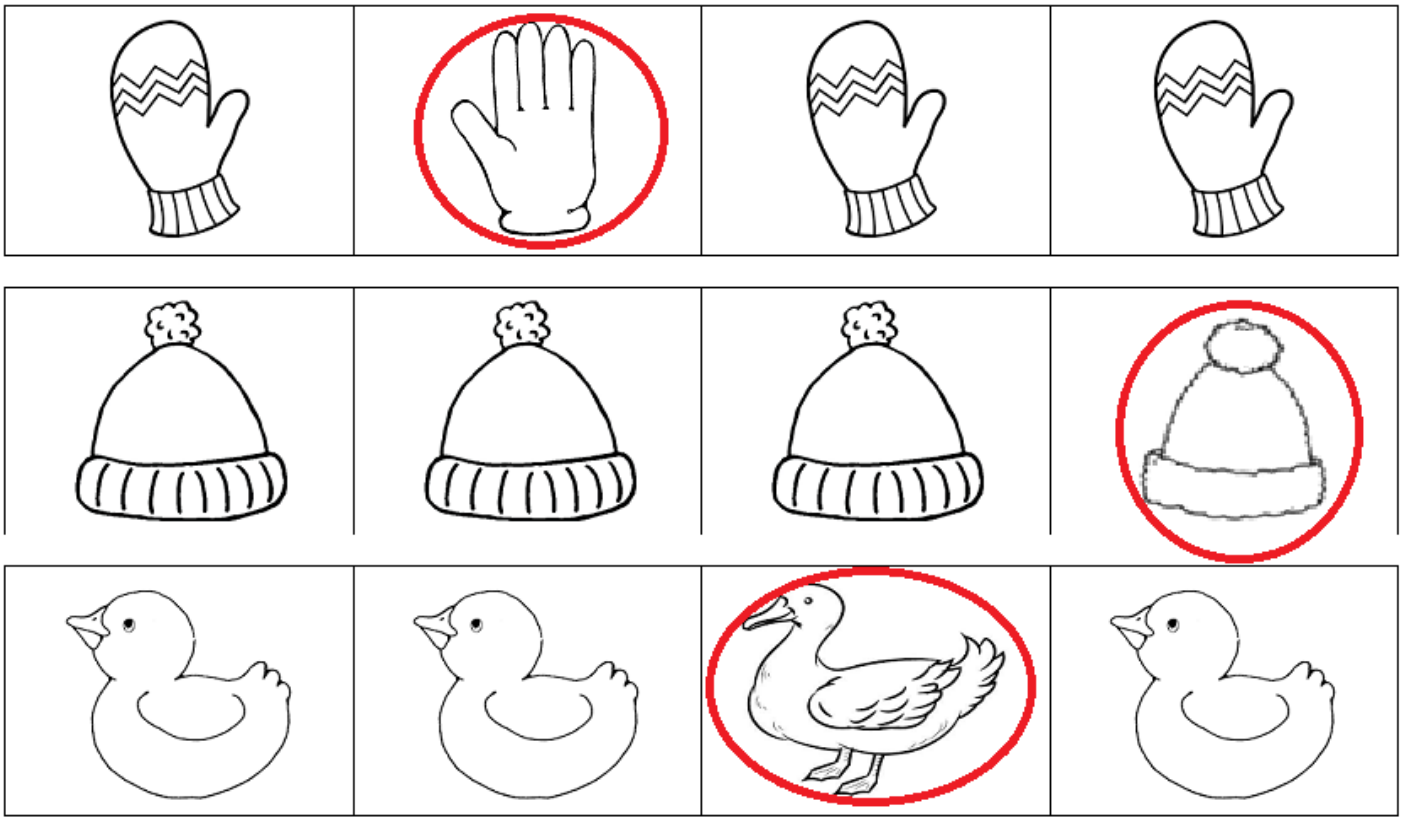

Circle the object which is not same 3 x 1 = 3

V. Circle the following 2 x 1= 2

Circle the Tall object	Circle the big object
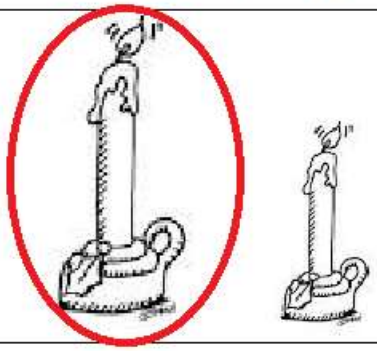	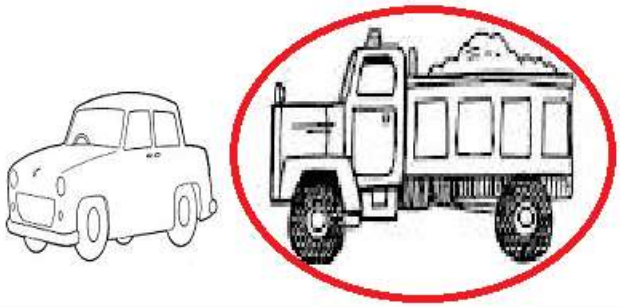

MATH ORAL MARKS :10

Tell the Numerals

1 to 10