EVERWIN VIDHYASHRAM
PERIODIC ASSESSMENT - 1

NAME : _____ LKG –

16.07.2019 ENGLISH WRITTEN MARKS : 20

I. Circle the odd picture 3 x 2 = 6

F	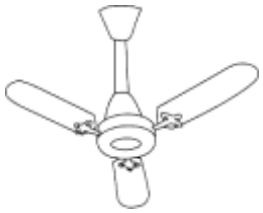	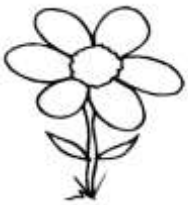	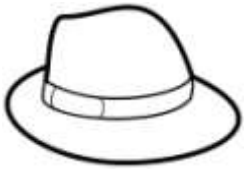	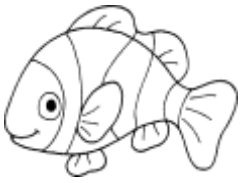

B	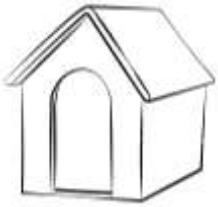	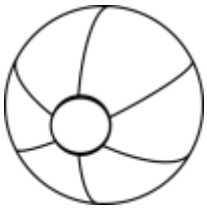	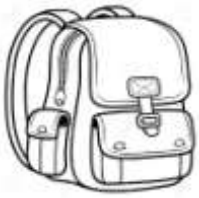	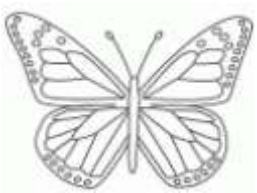

D	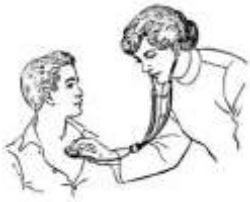	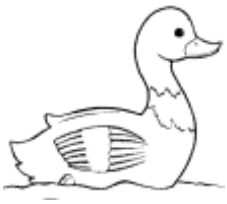	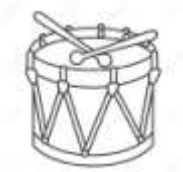	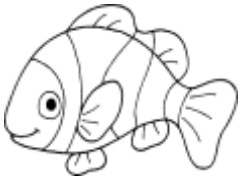

II. Circle the correct letter: 4 x 1 = 4

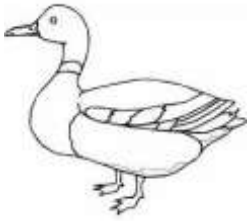		
D	B	O

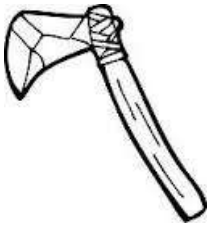		
A	B	C

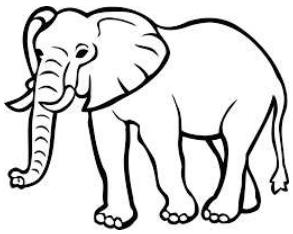		
G	H	E

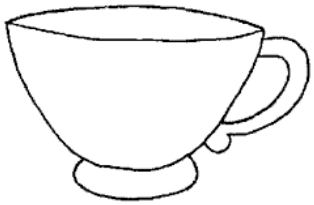		
C	F	G

III.

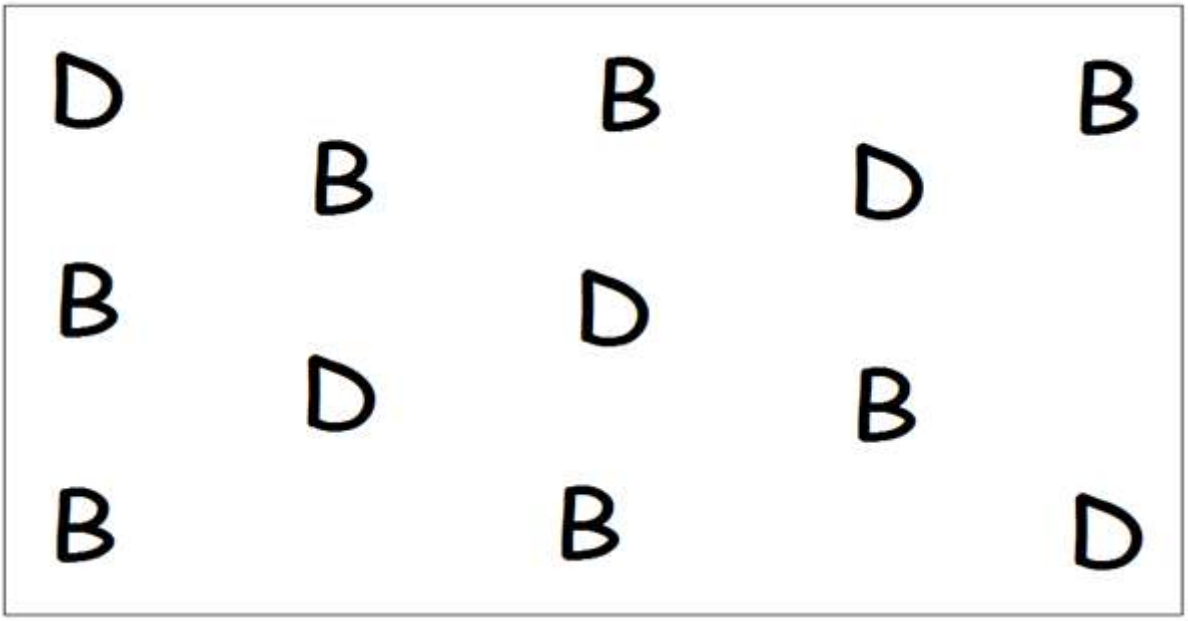

Identify the letter 'D' and circle 5 x 1 = 5

IV.

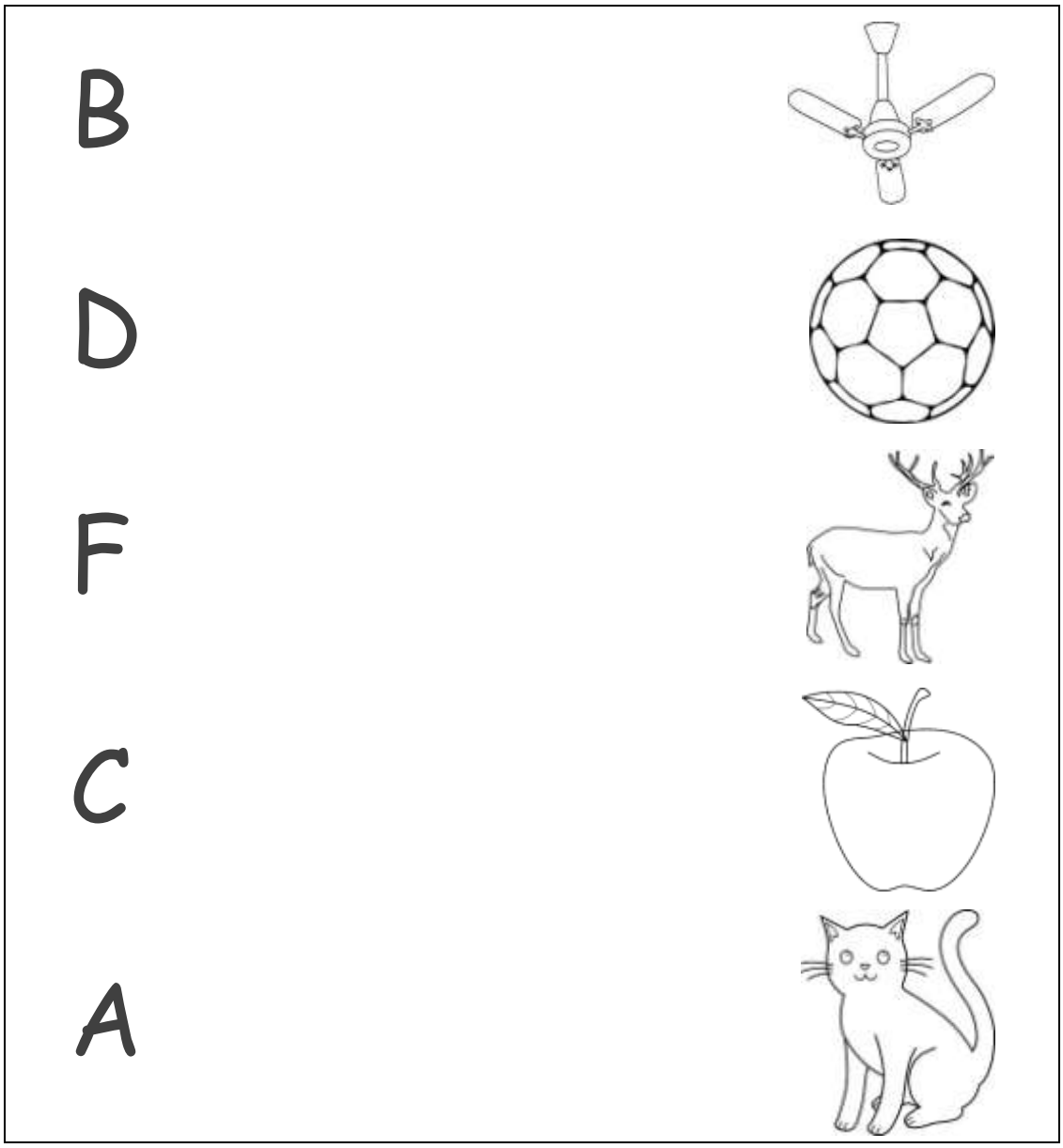

Match the following 5 x 1 = 5