EVERWIN VIDHYASHRAM

HALF YEARLY ASSESSMENT

NAME: _____ PREKG - _____

13.09.2019 MATHS CONCEPTS 20 Marks

I. Identify the following 4 x 5 = 20

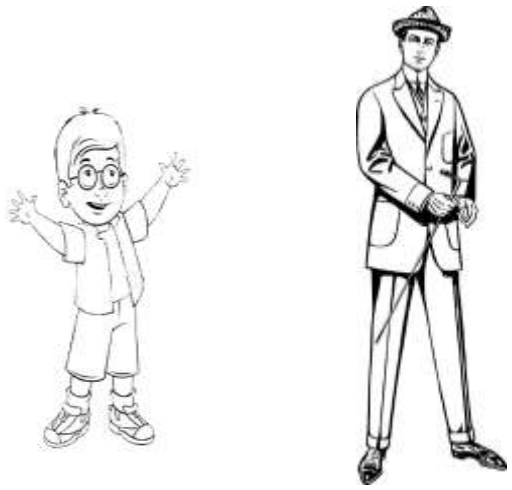	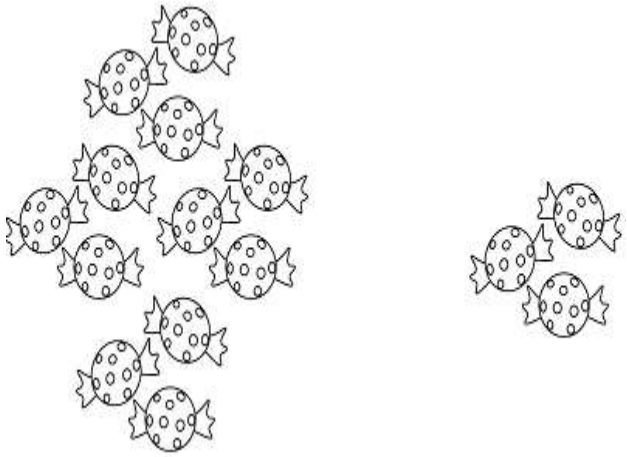
SHORT	MORE

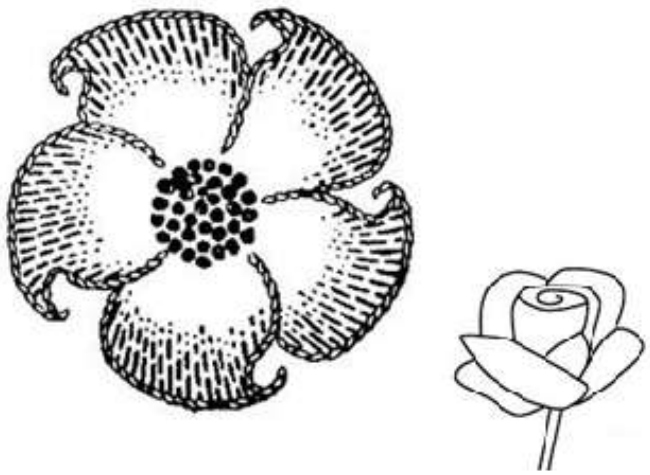	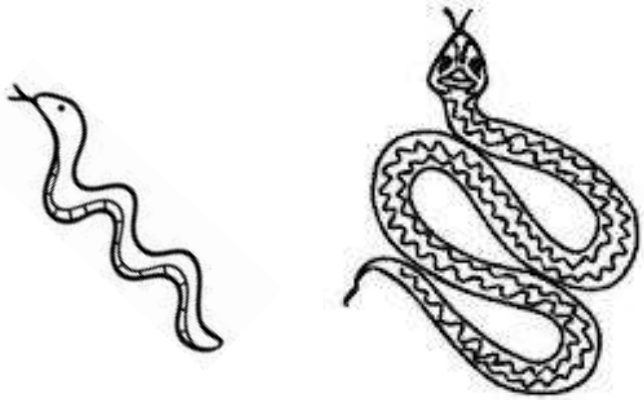
BIG	LONG