EVERWIN VIDHYASHRAM

COMPREHENSIVE REVISION PROGRAMME - HYA

NAME: _____ PREKG - _____

03.09.2019 MATHS CONCEPTS 10 Marks

I. Identify the following 5 x 2 = 10

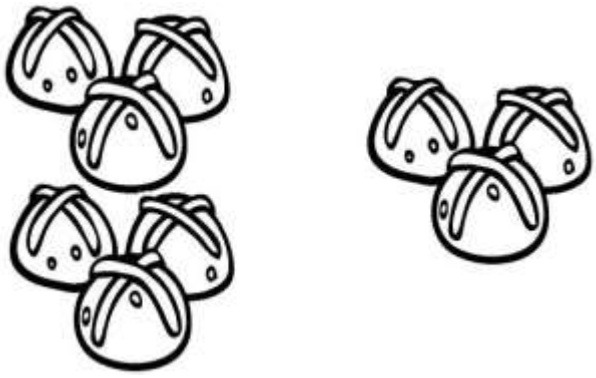	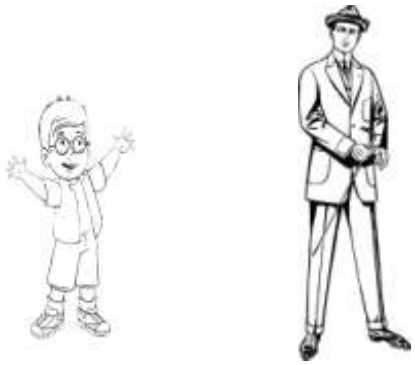
MORE	TALL

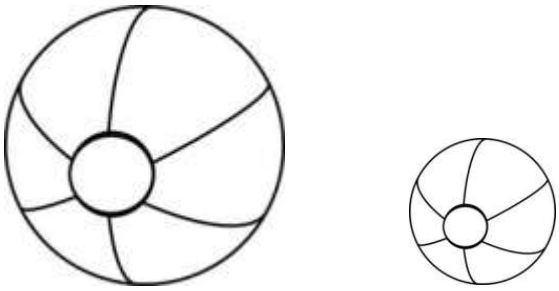	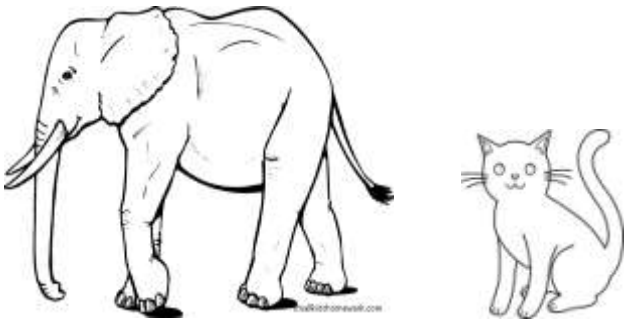
SMALL	BIG

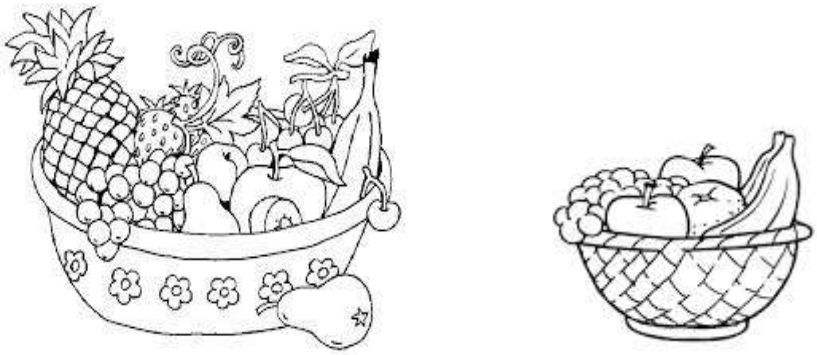
LESS